כמה יש מכל סוג (חנוכה)

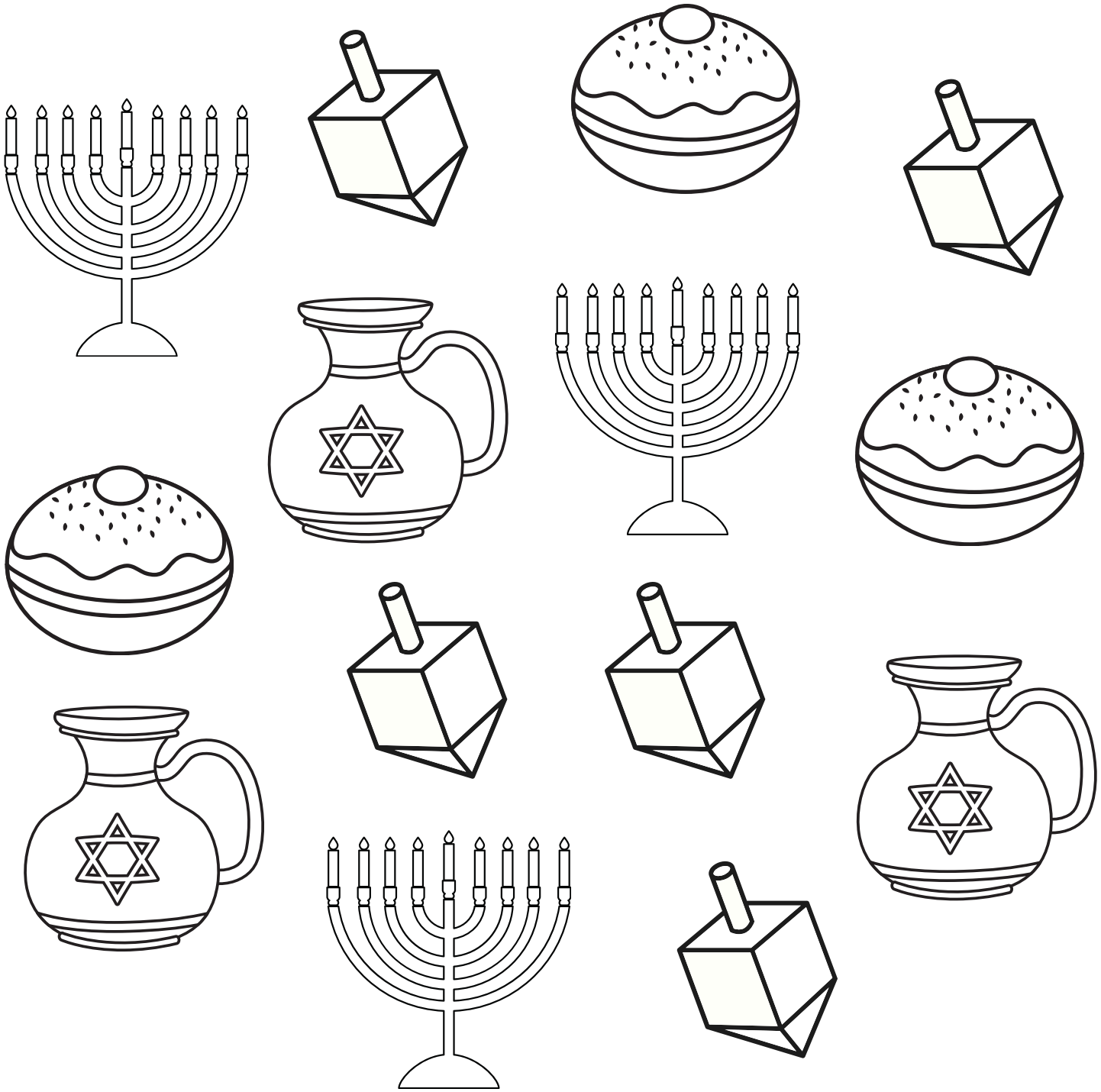

ספרו כמה פריטים יש מכל סוג וכתבו את המספר למטה

מספר החנוכיות: _____ מספר הסופגניות: _____

מספר הסביבונים: _____ מספר הכדים: _____

דפי עבודה לילדים
www.worksheets4kids.co.il