סופרים כמויות

הקיפו בעיגול את הקבוצה שיש בה את הכמות המתאימה
למספר המוצג בכל שורה

5

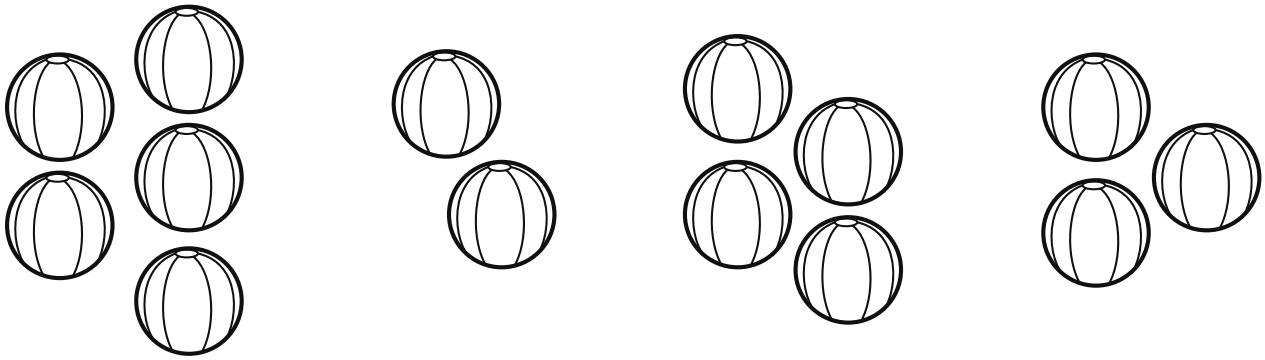

3

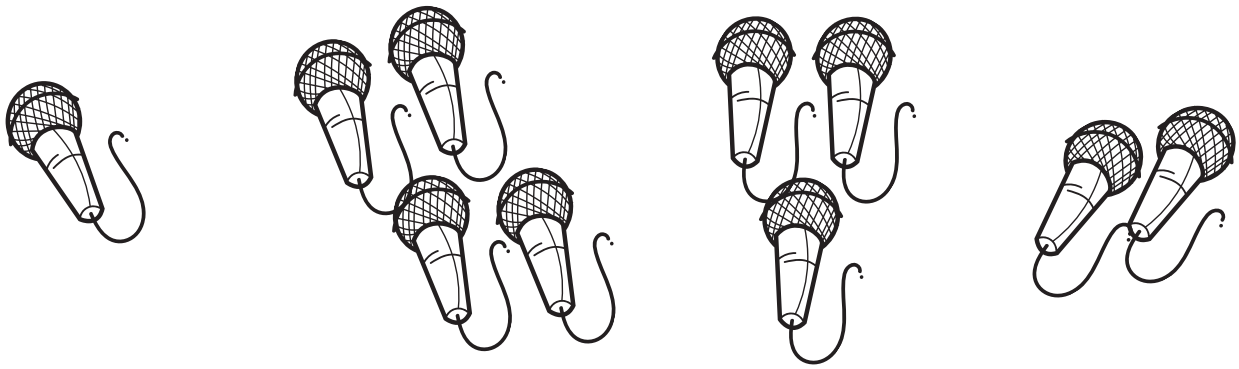

6

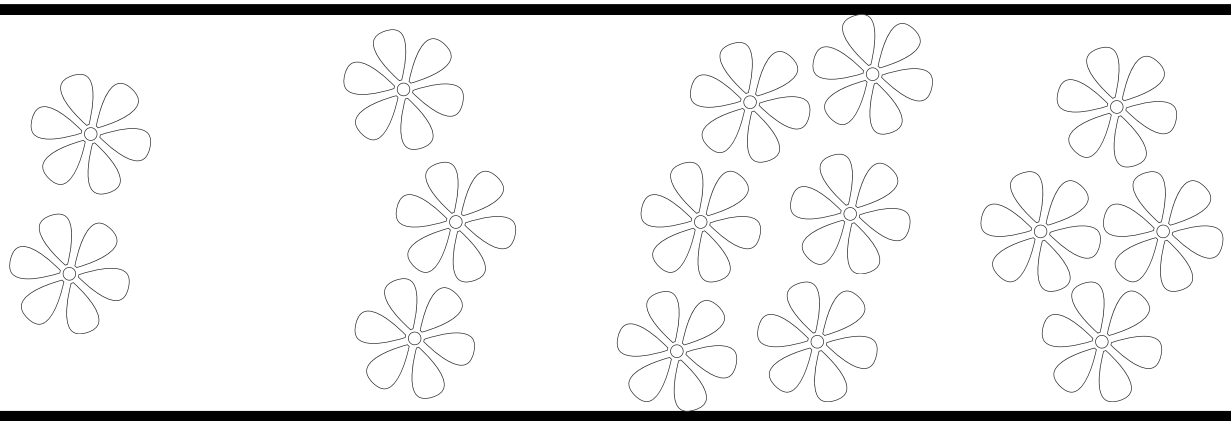

8

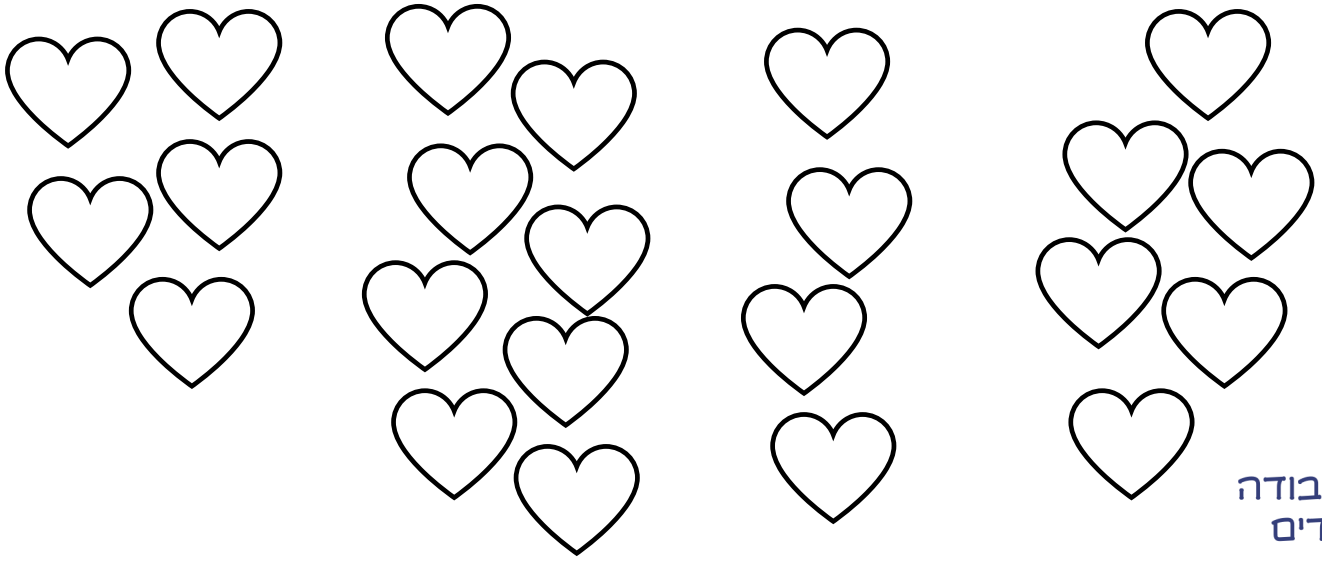

דפי עבודה לילדים
https://worksheets4kids.co.il